

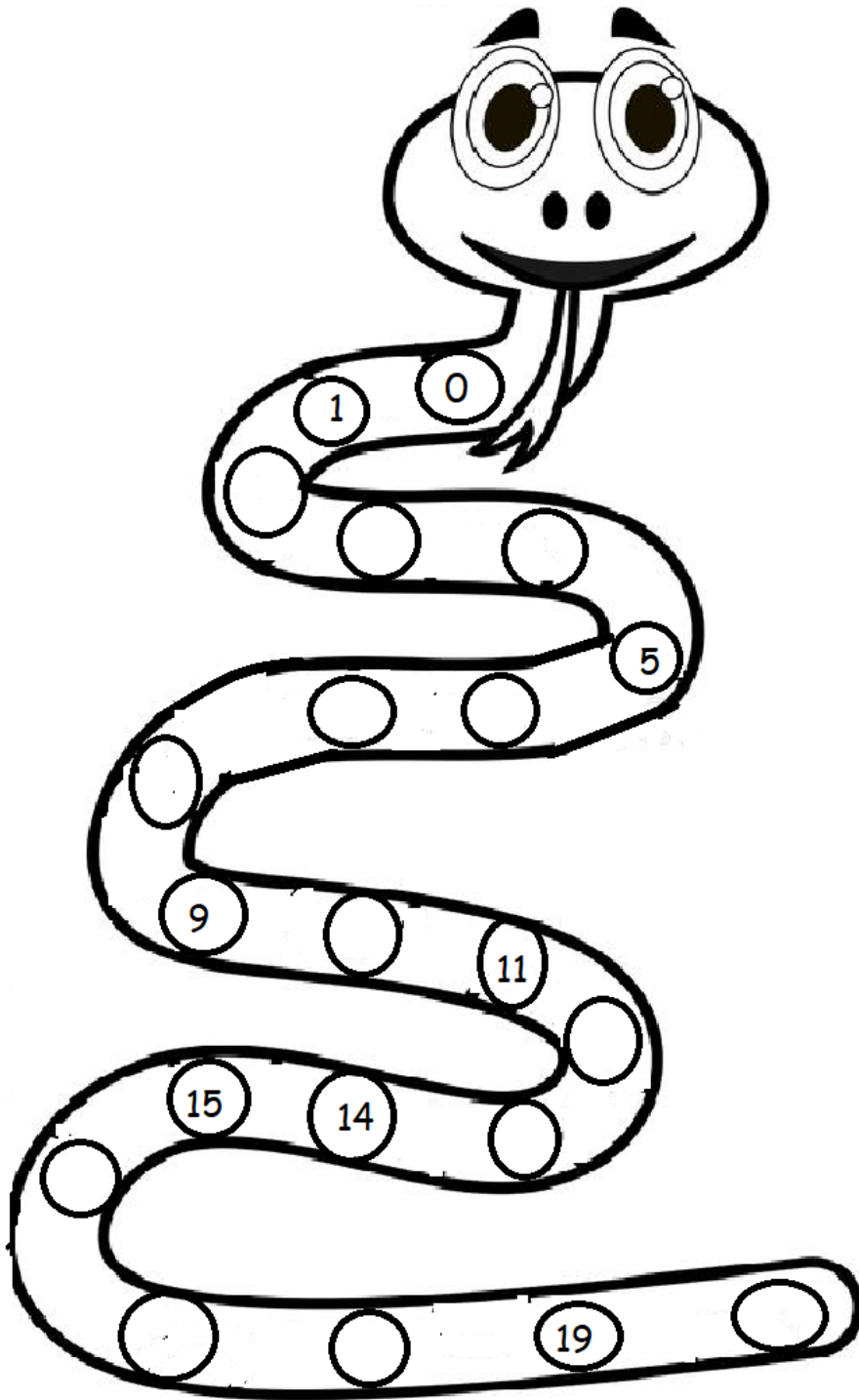
Name: \_\_\_\_\_

Grade 2


Maths

Topic: Numbers - (0 to 20)


1. I write the missing numerals.




2. I count and I write the correct numeral in the box.



A rounded rectangular box containing two rows of seven outline drawings of apples. To the right of the second row is a square box for writing the answer.



A rounded rectangular box containing two rows of ten outline drawings of lit candles. To the right of the second row is a square box for writing the answer.



A rounded rectangular box containing two rows of ten outline drawings of sitting dogs. To the right of the second row is a square box for writing the answer.

3. I match.

6

eleven

9

eighteen

11

twenty

10

fifteen

15

ten

18

six

20

nine

4. I write the number names.

a) 0 \_\_\_\_\_

b) 3 \_\_\_\_\_

c) 12 \_\_\_\_\_

d) 11 \_\_\_\_\_

e) 7 \_\_\_\_\_

f) 6 \_\_\_\_\_

g) 17 \_\_\_\_\_

h) 1 \_\_\_\_\_

i) 5 \_\_\_\_\_

j) 19 \_\_\_\_\_

k) 13 \_\_\_\_\_

l) 12 \_\_\_\_\_

5. I join the dots.

